Unit # 15 – MEAN / AVERAGE
Sec: A Mean & Sec: B More on mean

Answers of the given home work

Activity book page : 108

Solved Worksheet

Please check your answers and correct the wrong ones

Worksheet → Mean /Average

Finding the Average

Directions: Find the averages of the numbers below. Show your work for each average.

Example: 6, 5, 6, 7 = 6+5+6+7 = 24 ÷ 4 = 6 The average is 6.

4, 6, 5

5

8, 7, 5, 4

6

9, 10, 10, 7, 9

9

13, 16, 18, 13

15

25, 32, 19, 27, 32

27

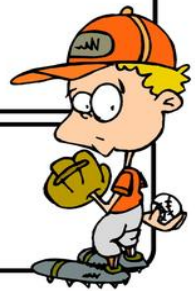

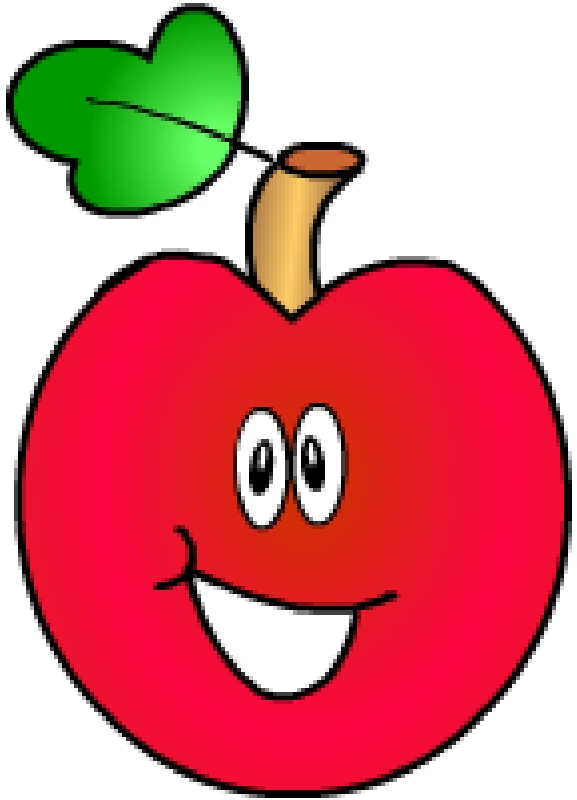

Activity book pg:108 Q.no.1 & 2

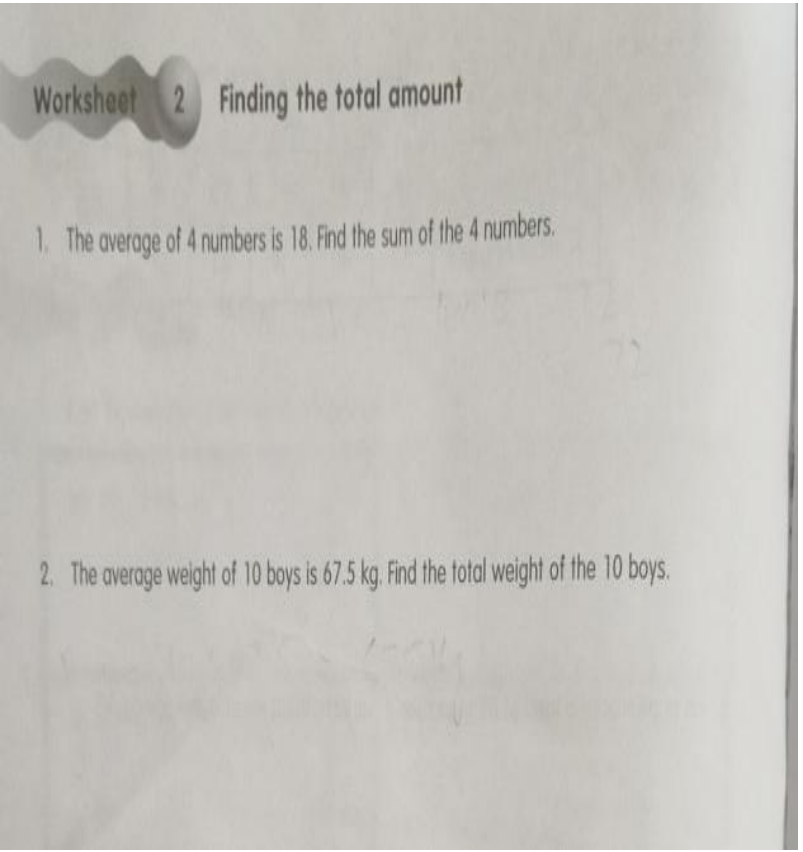

Worksheet 2 Finding the total amount

1. The average of 4 numbers is 18. Find the sum of the 4 numbers.

2. The average weight of 10 boys is 67.5 kg. Find the total weight of the 10 boys.

1. Mean /Average of four numbers = 18
No. of items = 4
Total number = mean x No. of items
= 18 x 4 = 72
Sum of four numbers = 72

2. Mean /Average weight = 67.5 kg
No. of boys = 10
Total number = mean x No. of boys
= 67.5 x 10 = 675.0
Total weight = 675 kg

Activity book pg:108 Q.no.3 &4

3.

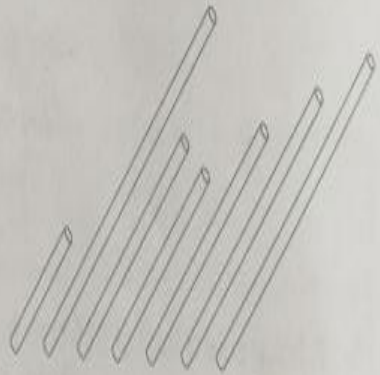

The average length of the 7 poles shown below is 25 cm. What is their total length? Write your answer in metres and centimetres.

4. A boy spent an average of $2.50 of his pocket money from Monday to Friday. What was the total amount he spent over the 5 days?

3. Mean /Average length = 25cm
No. of items (poles) = 7
Total length = mean x No. of items
= 25 x 7 = 175
Total length = 175 cm = 1m 75c

4. Mean /Average = $2.50
No. of days = 5
Total amount = mean x No. of days
= 2.50 x 5 = 12.50
Total amount = $12.50